Base 10

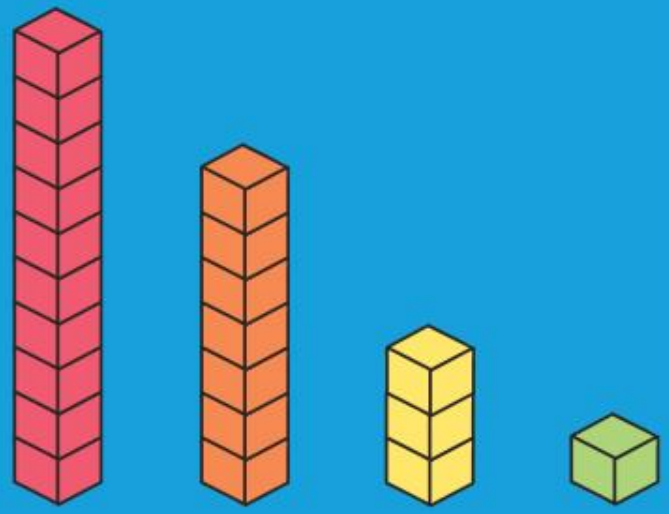

twinkl

twinkl
Quality Standard
Approved

What is the number?

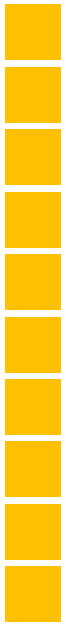

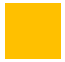

tens

11

ones

twinkl.com

What is the number?

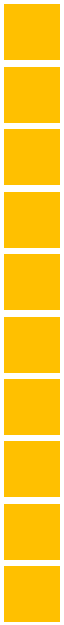

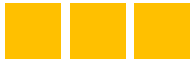

tens

13

ones

twinkl.com

Which shows 15 ?

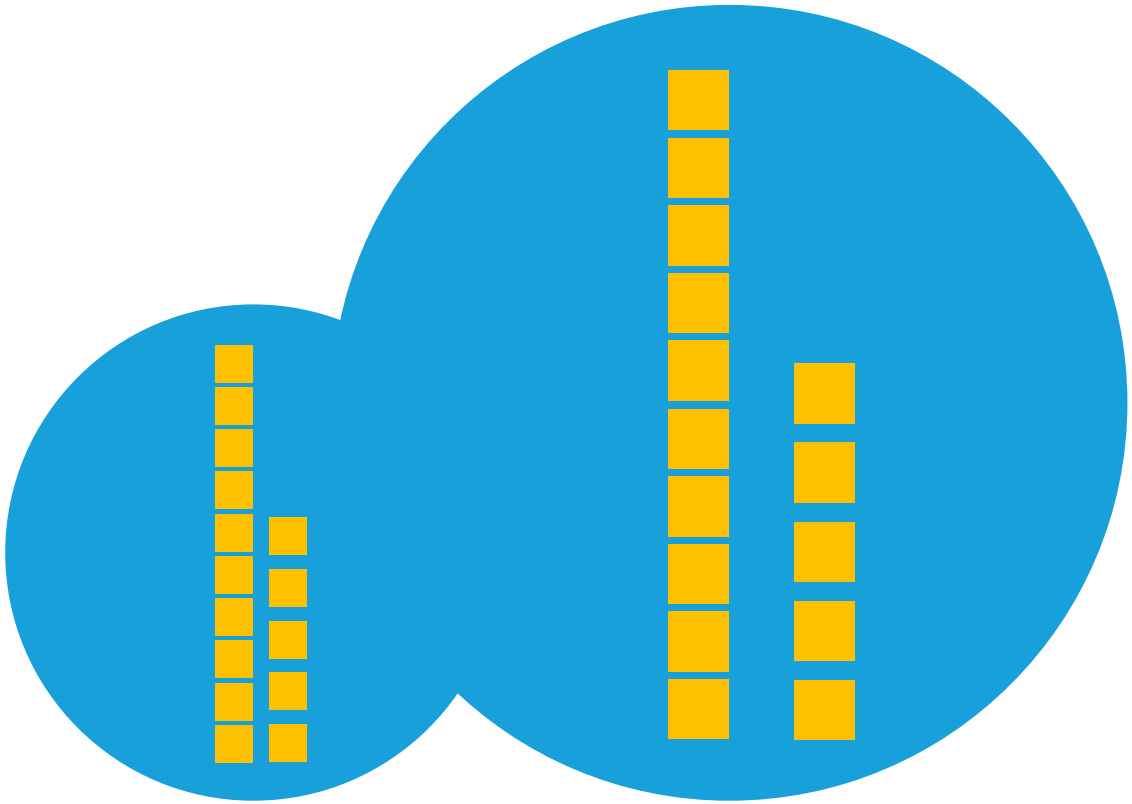

twinkl.com

What is the number?

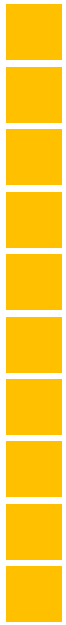

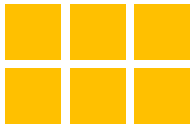

tens

16

ones

twinkl.com

What is the number?

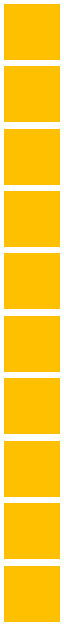

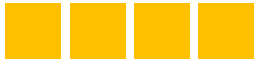

tens

14

ones

twinkl.com

Which shows 22 ?

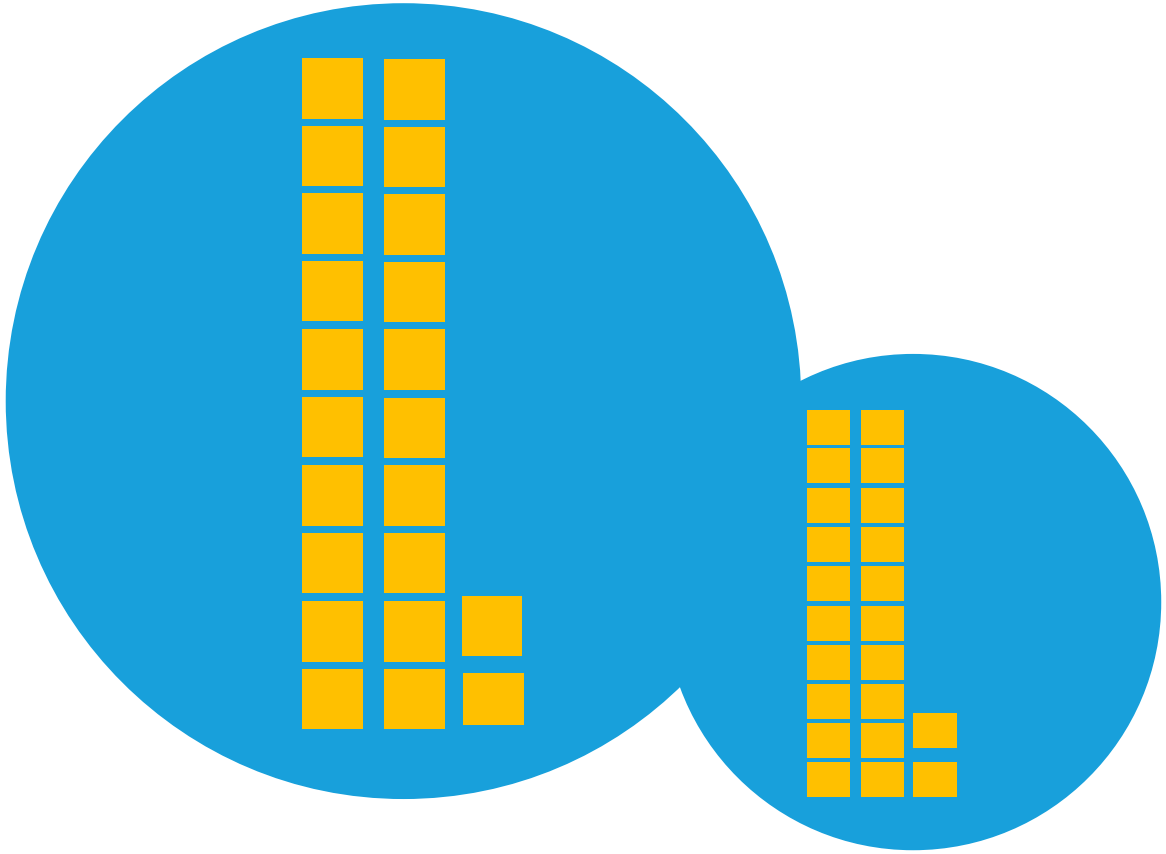

twinkl.com

What is the number?

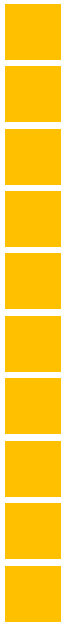

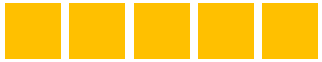

tens

15

ones

twinkl.com

What is the number?

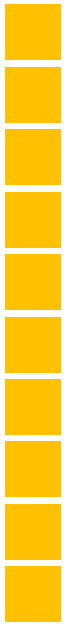

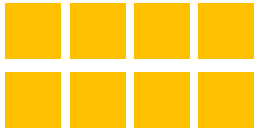

tens

18

ones

twinkl.com

Which shows 31 ?

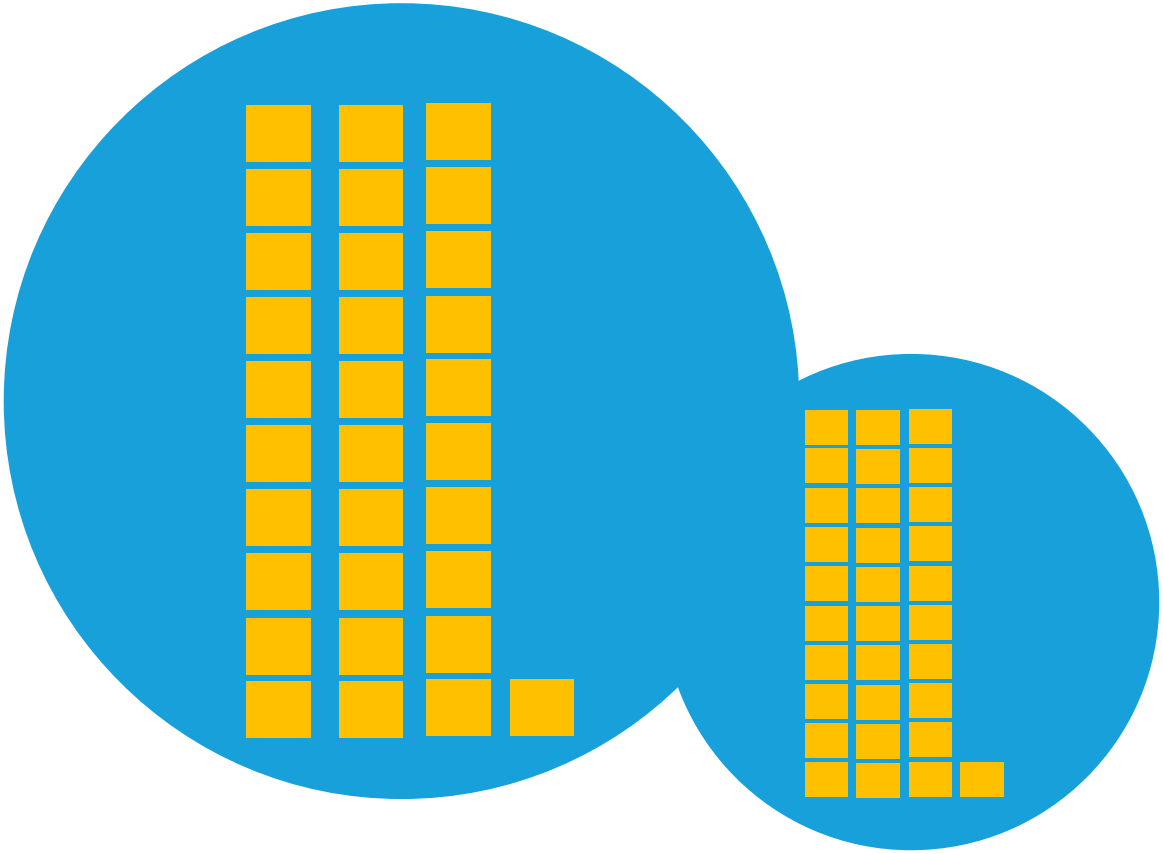

twinkl.com

What is the number?

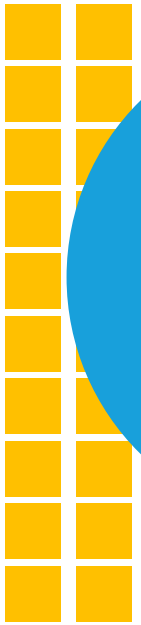

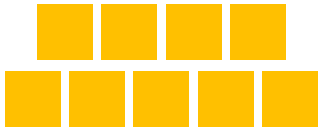

tens

29

ones

twinkl.com

twinkl.com

What is the number?

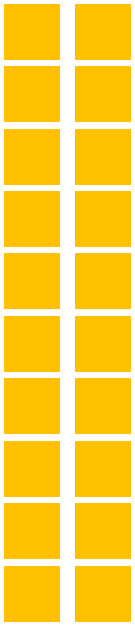

tens

27

ones

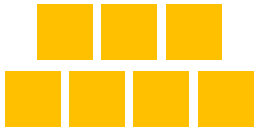

twinkl.com

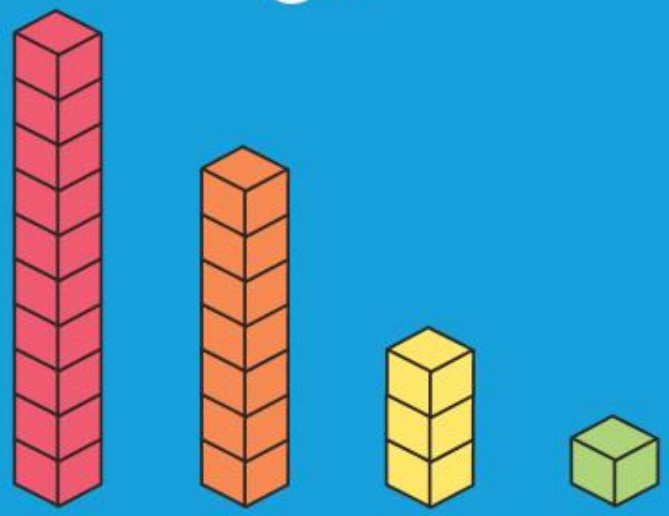

twinkl
Quality Standard Approved